SATPREP Name_____

Assignment : Write equation of Line

Date_____

Write the equation of line.

1)

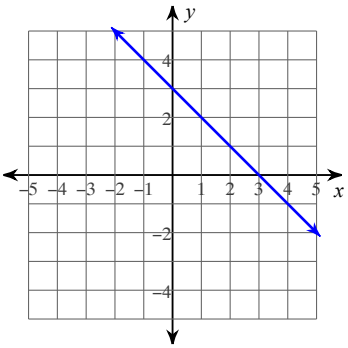

2)

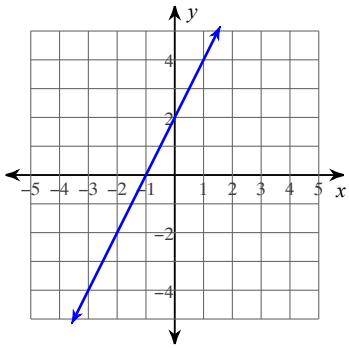

3)

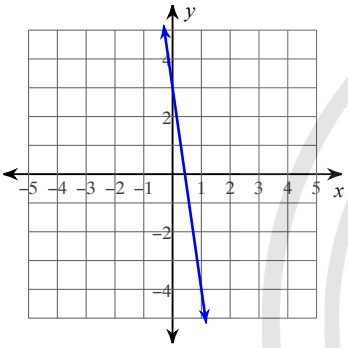

4)

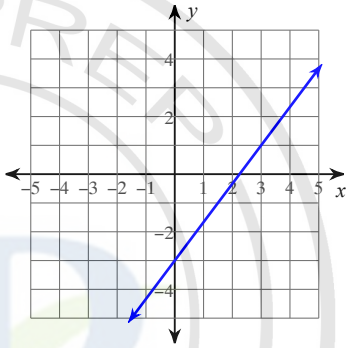

5)

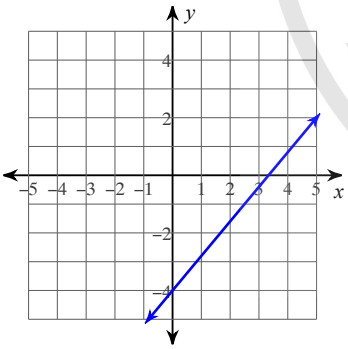

6)

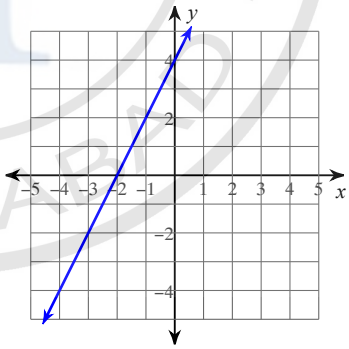

7)

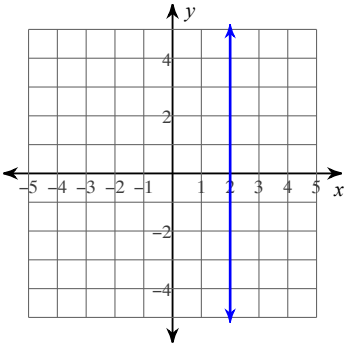

8)

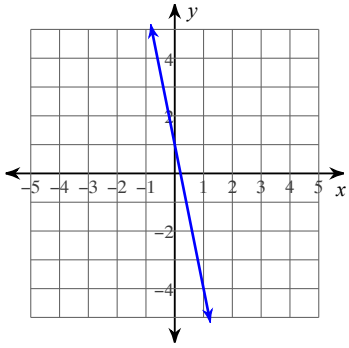

SAT PREP SP AHMEDABAD

9)

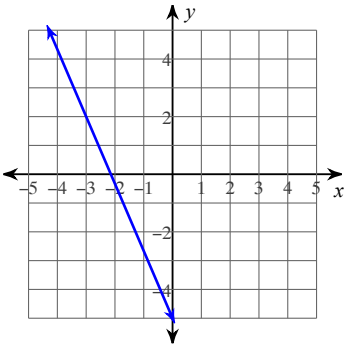

10)

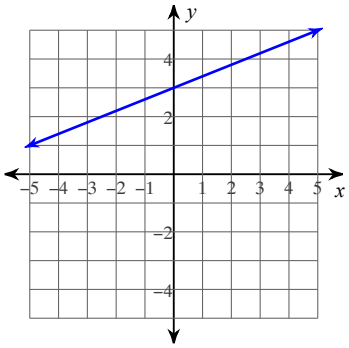

11)

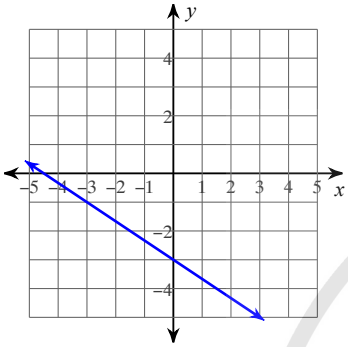

12)

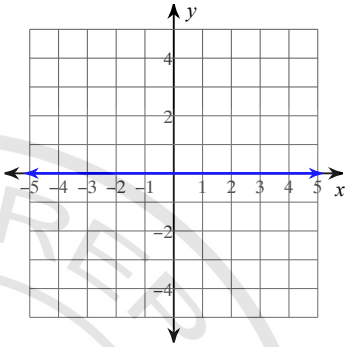

13)

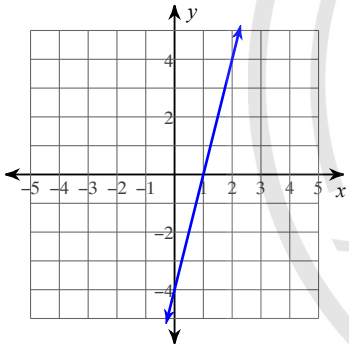

14)

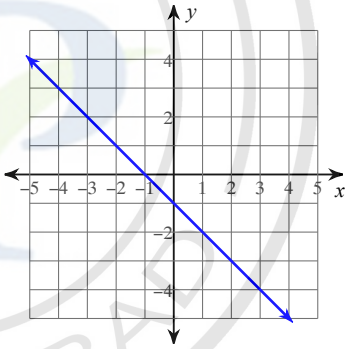

15)

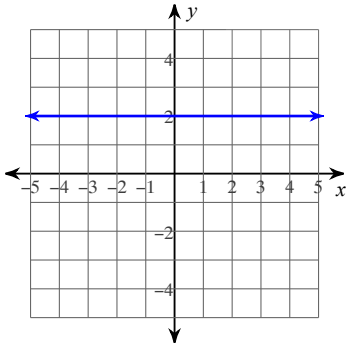

16)

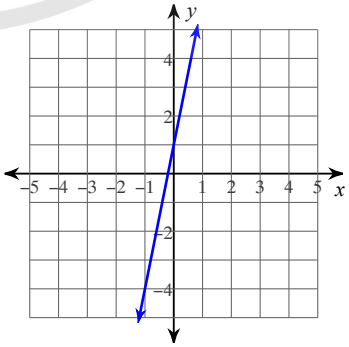

SAT PREP
SP
AHMEDABAD

17)

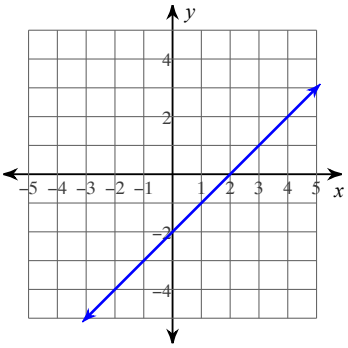

18)

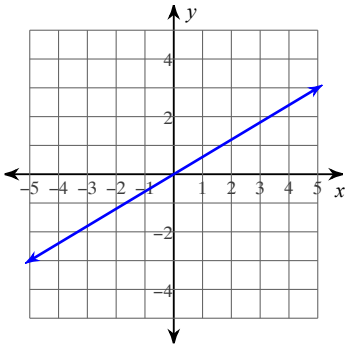

19)

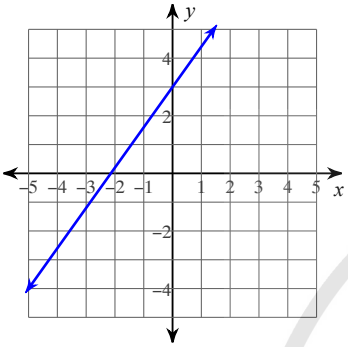

20)

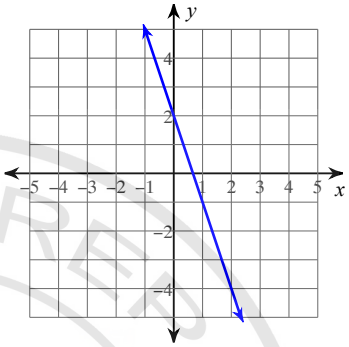

SAT PREP
SP
AHMEDABAD

Answers to Assignment : Write Equation of Line

1) $y = -x + 3$

2) $y = 2x + 2$

3) $y = -7x + 3$

4) $y = \frac{4}{3}x - 3$

5) $y = \frac{6}{5}x - 4$

6) $y = 2x + 4$

7) $x = 2$

8) $y = -5x + 1$

9) $y = -\frac{7}{3}x - 5$

10) $y = \frac{2}{5}x + 3$

11) $y = -\frac{2}{3}x - 3$

12) $y = 0$

13) $y = 4x - 4$

14) $y = -x - 1$

15) $y = 2$

16) $y = 5x + 1$

17) $y = x - 2$

18) $y = \frac{3}{5}x$

19) $y = \frac{7}{5}x + 3$

20) $y = -3x + 2$

SAT PREP
SP
AHMEDABAD