SATPREP
Assignment:*Area of Polygon*

Easy

1. A rectangular frame with a 1-inch margin is placed around a rectangular picture with dimensions of 8 inches by 10 inches. What is the area of the frame itself in square inches?
   a) 40
   b) 44
   c) 48
   d) 52

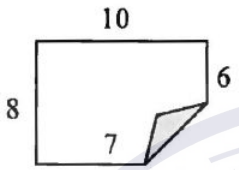

2. The figure above was originally a rectangle. What is the area of the figure after one corner was folded over as shown above?
   a) 70
   b) 72
   c) 75
   d) 77

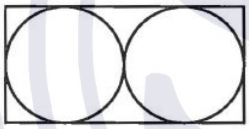

3. In the figure above, two congruent circles are inscribed in a rectangle. If the area of one circle is 9π, what is the area of the rectangle?
   a) 24
   b) 27
   c) 36
   d) 72

4. If no wallpaper is wasted, how many square feet of wall paper is needed to cover a rectangular wall that is 5 yards by 7 yards (1 yard = 3 feet)?
   a) 35 square feet
   b) 105 square feet
   c) 300 square feet
   d) 315 square feet

SAT PREP SP www.satprep.co.in

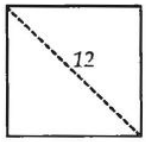

5. What is the area of the square above?
   a) 64
   b) 72
   c) 100
   d) 144

Medium

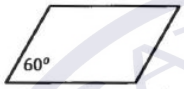

6. If the parallelogram above has side lengths all equal to 12, what is the area of this parallelogram?
   a) 72
   b) $72\sqrt{2}$
   c) $72\sqrt{3}$
   d) 144

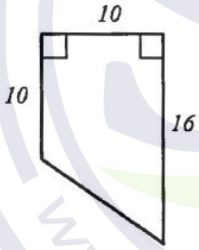

7. What is the area of above quadrilateral?

8. In rectangle WXYZ, point A is the midpoint of XY. If the area of ΔWXA is 2, what is the area of rectangle WXYZ?

SAT PREP
www.satprep.co.in

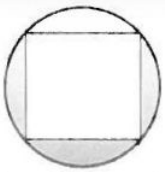

9. A square is inscribed inside a circle as shown in the figure above. If the radius of the circle is 2, what is the area of the shaded region?

Hard

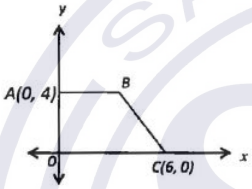

10. In the xy-coordinate plane, AB is parallel to the x-axis. If AO = AB, what is the area of quadrilateral ABCO?
    a) 12
    b) 16
    c) 18
    d) 20

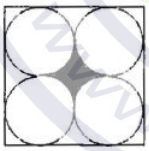

11. If 4 congruent circles of radius 1 are tangent to the sides of a square as shown in the figure above, what is the area of the shaded region?
    a) $1 + \pi$
    b) $2 + \pi$
    c) $4 - \pi$
    d) $6 - \pi$

SAT PREP
www.satprep.co.in